# What Time Is It?

## ☐ STEP 1. FIGURE OUT THE HOUR.

a.

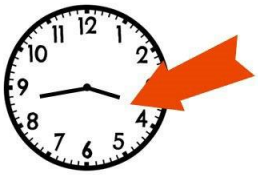

Find the short hand.

b.

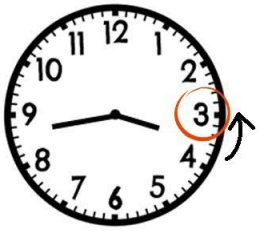

Find the big number at or behind the short hand.

## ☐ STEP 2. NEXT COMES THE COLON. :

## ☐ STEP 3. FIGURE OUT THE MINUTE.

a.

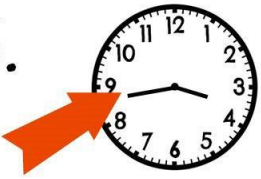

Find the long hand.

b.

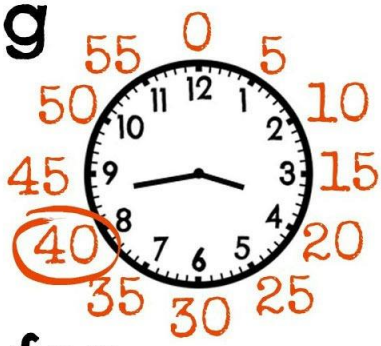

Count by 5's to the big number behind the long hand.

c.

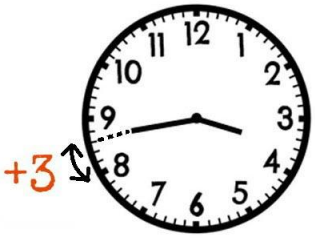

Add an extra minute for every tick mark past that big number.

3:43

Researchparent

# What Time Is It?

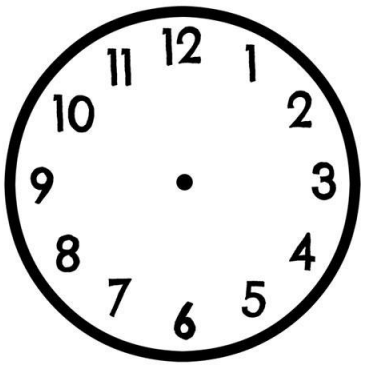


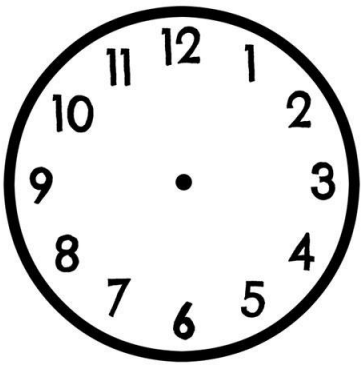


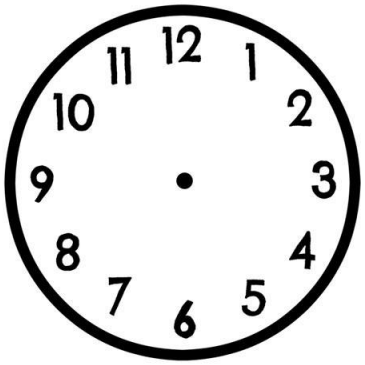


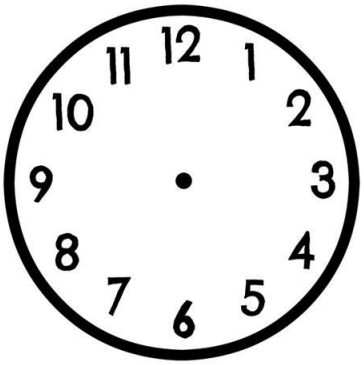


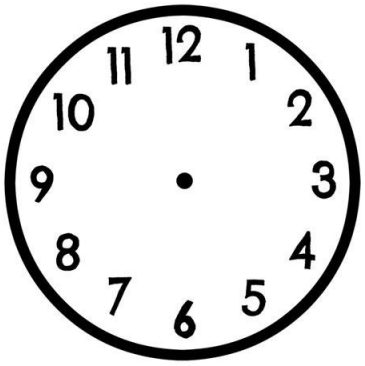


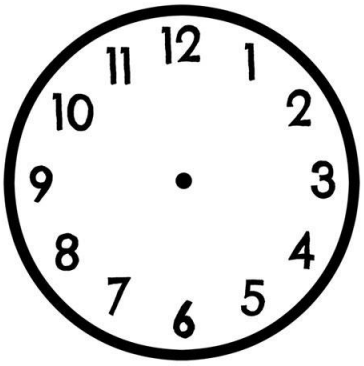


Researchparent

# What Time Is It?

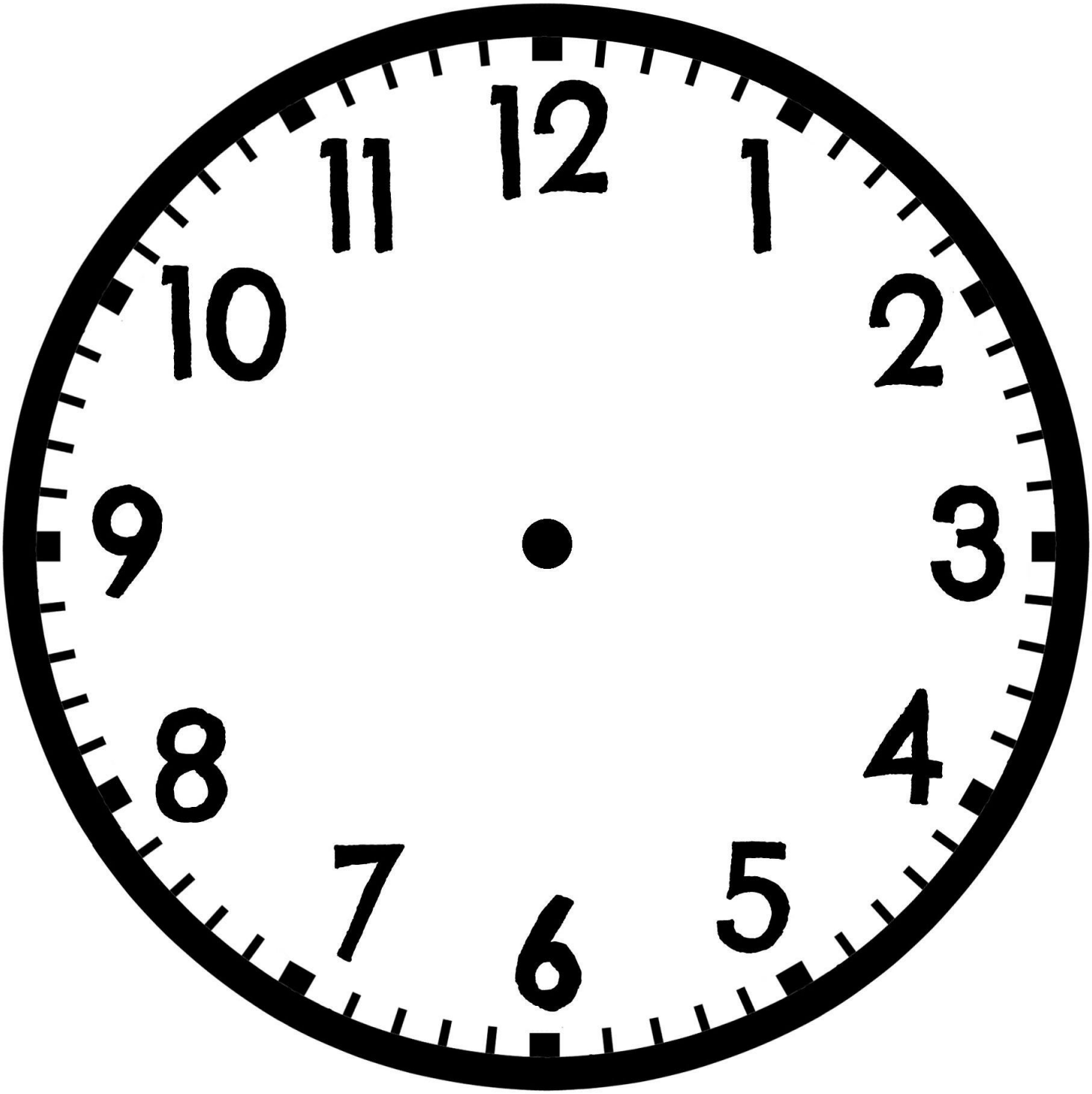


_____ : _____

Researchparent

# Optional Clock Hands

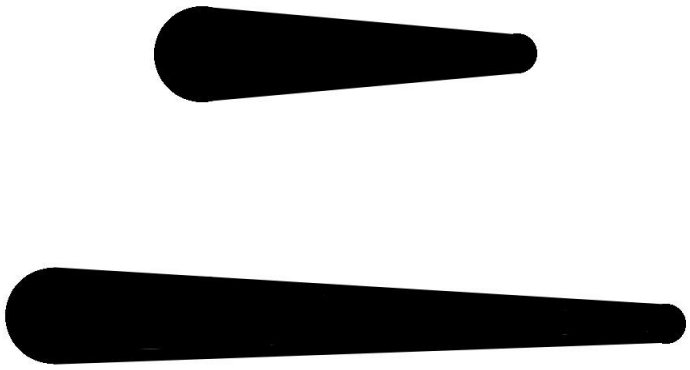